Creating Groups of 100

Name:

Determine how many groups of 100 can be created from the blocks shown.

Ex)

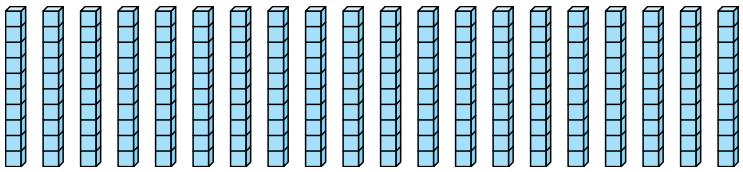

1)

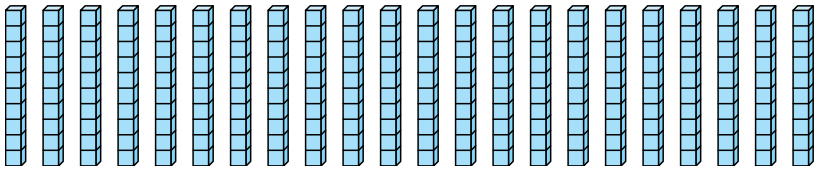

2)

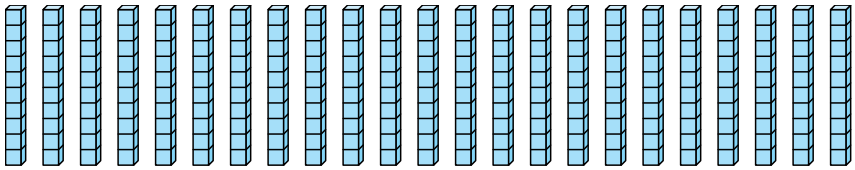

3)

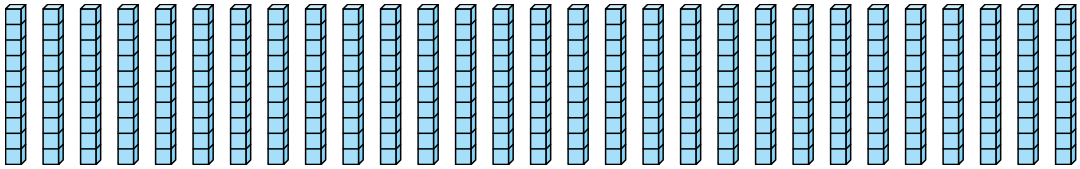

4)

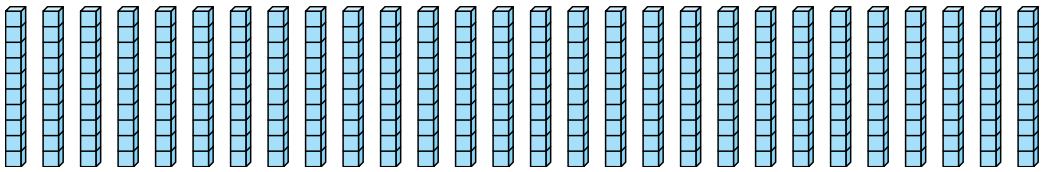

5)

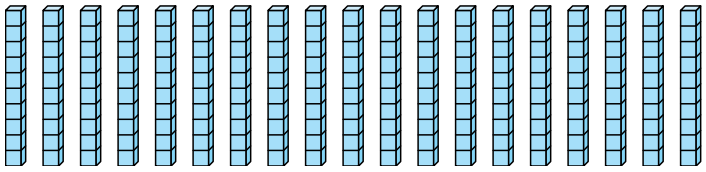

6)

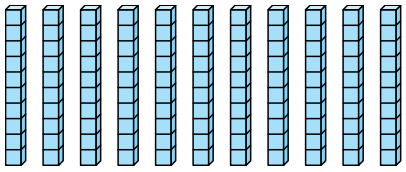

7)

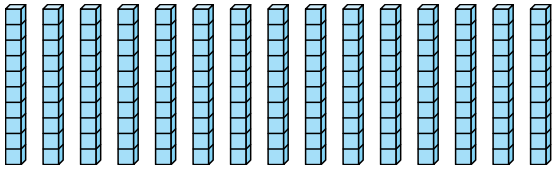

8)

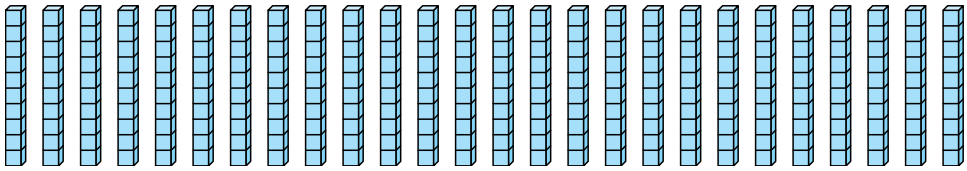

9)

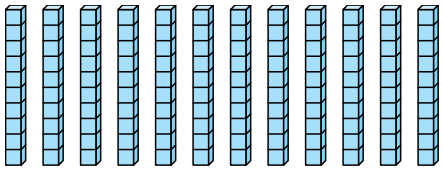

Answers

Ex. 2

1. _____

2. _____

3. _____

4. _____

5. _____

6. _____

7. _____

8. _____

9. _____

1-9	89	78	67	56	44	33	22	11	0

Creating Groups of 100

Name: **Answer Key**

Determine how many groups of 100 can be created from the blocks shown.

Ex)

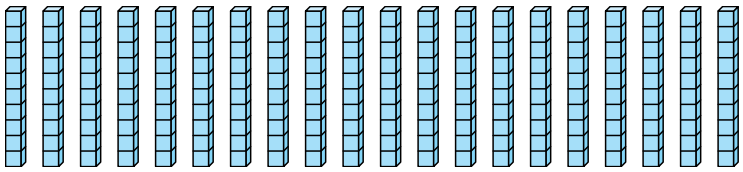

1)

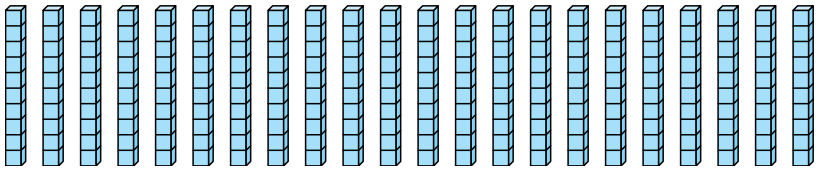

2)

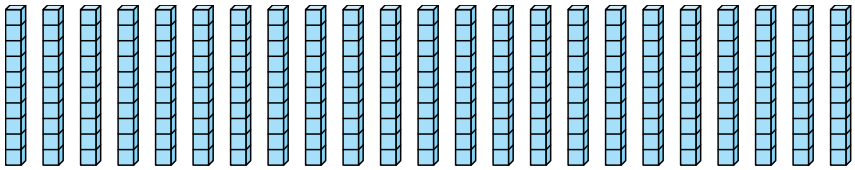

3)

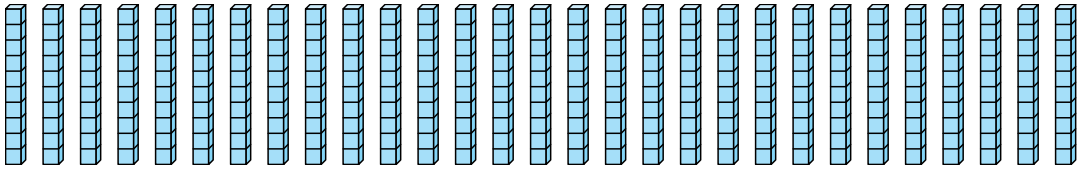

4)

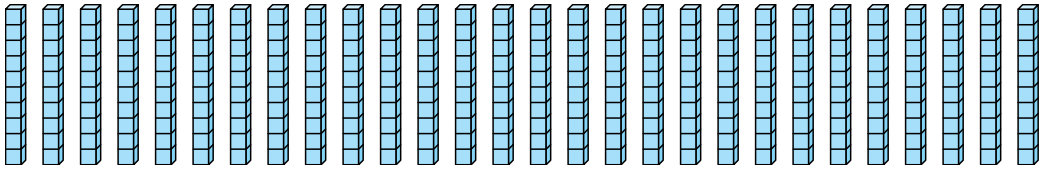

5)

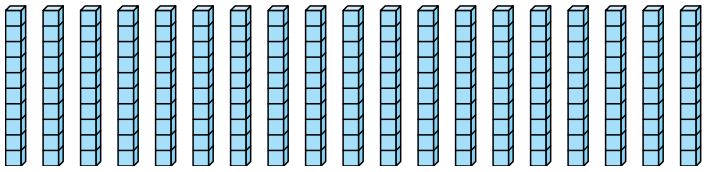

6)

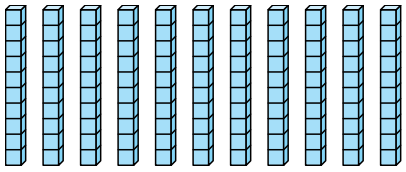

7)

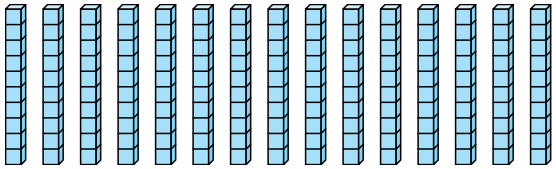

8)

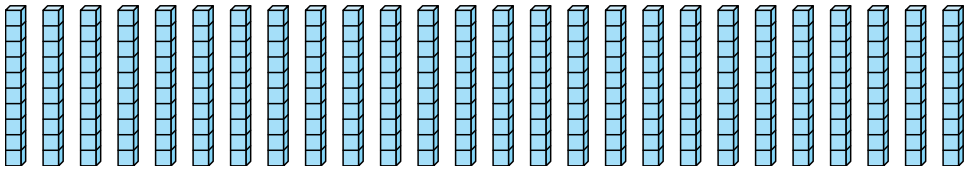

9)

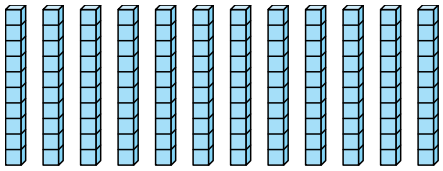

Answers

Ex.	2
1.	2
2.	2
3.	2
4.	2
5.	1
6.	1
7.	1
8.	2
9.	1